PUBLIC SCHOOL DARBHANGA
SESSION (2020-21)
CLASS-III
MATHEMATICS
SUBTRACTION

Write any 6 subtraction sentences that equals the numbers displayed on eachflower.

1)

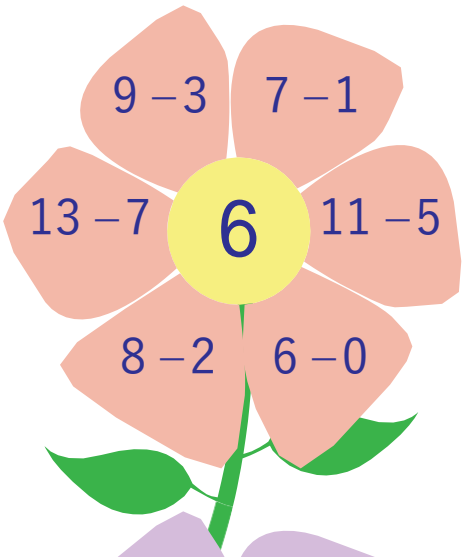

2)

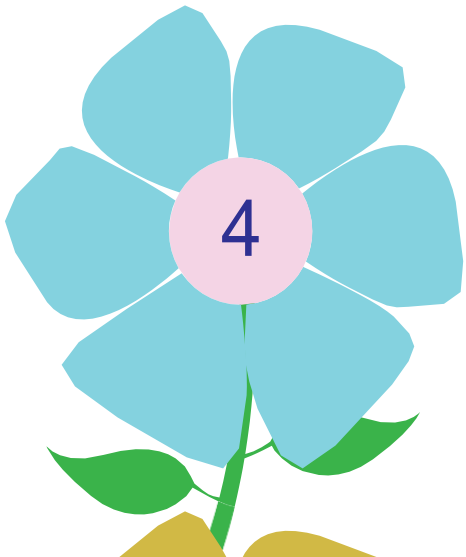

3)

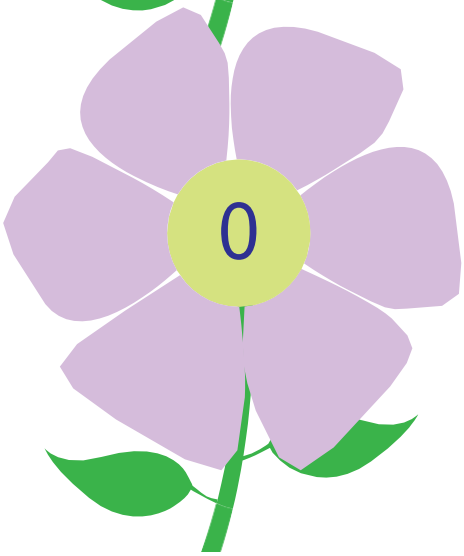

4)

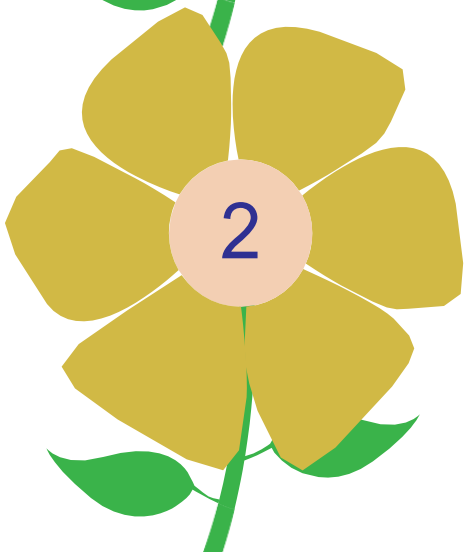

5)

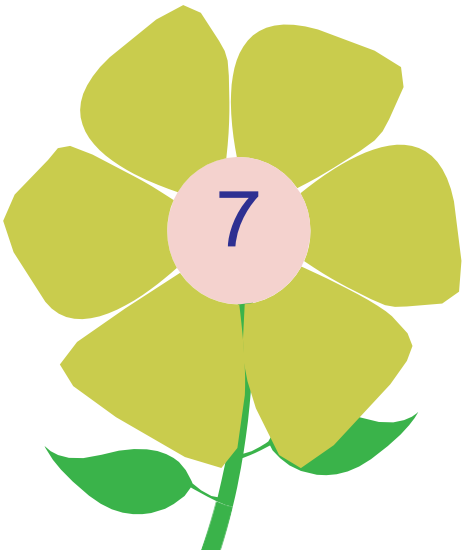

6)

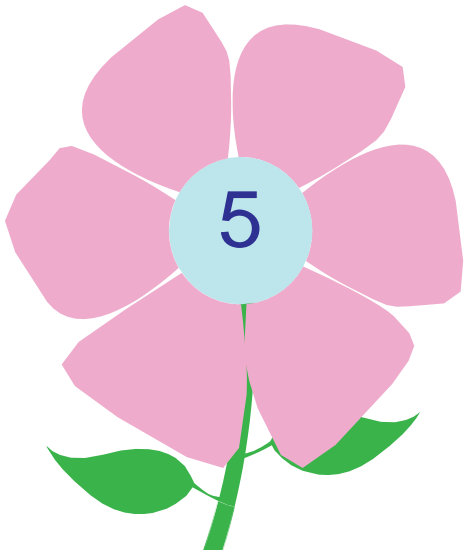

Name : _____ Answer key Score : _____

Subtraction Facts

Write any 6 subtraction sentences that equals the numbers displayed on each flower. (Answers may vary)

1)

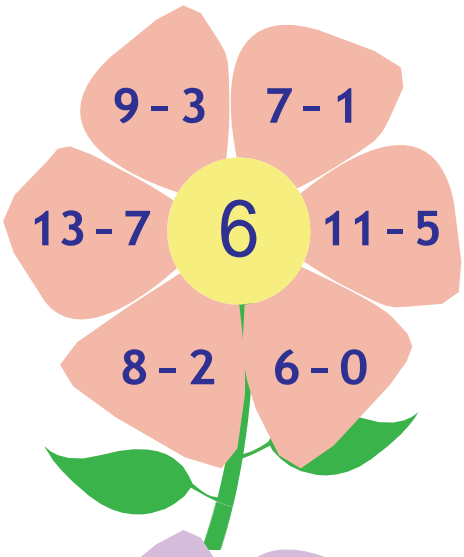

2)

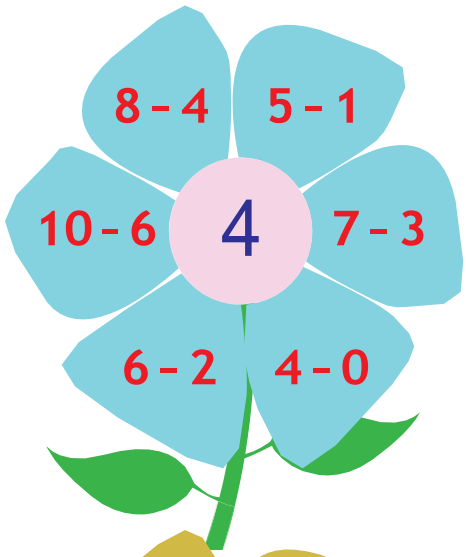

3)

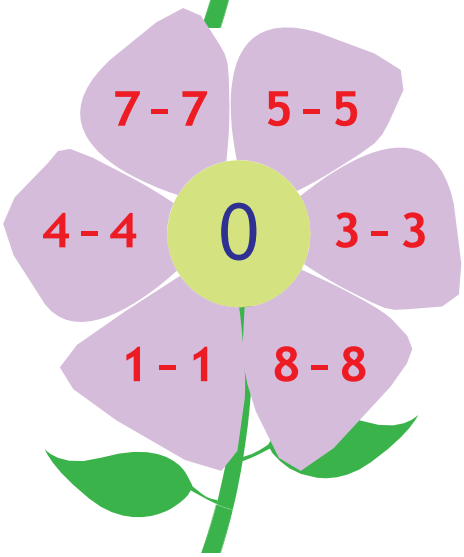

4)

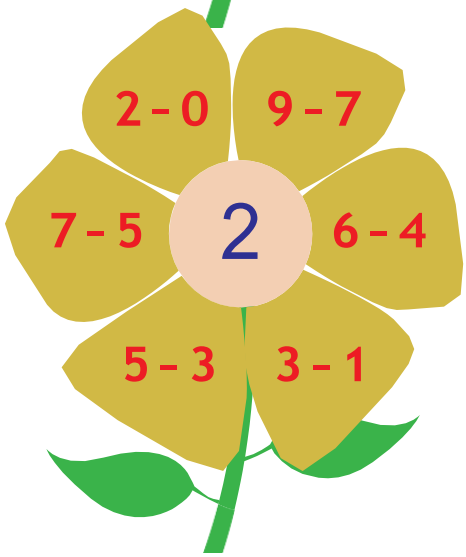

5)

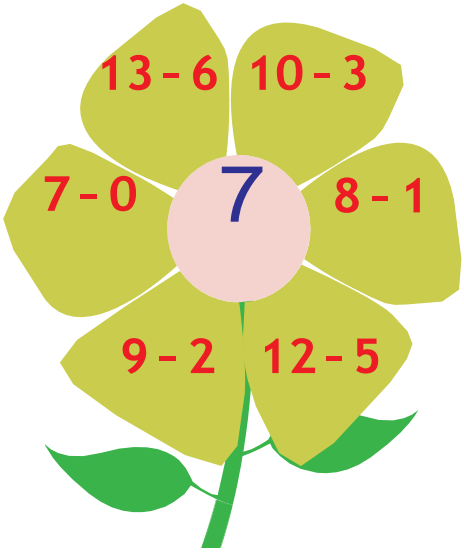

6)

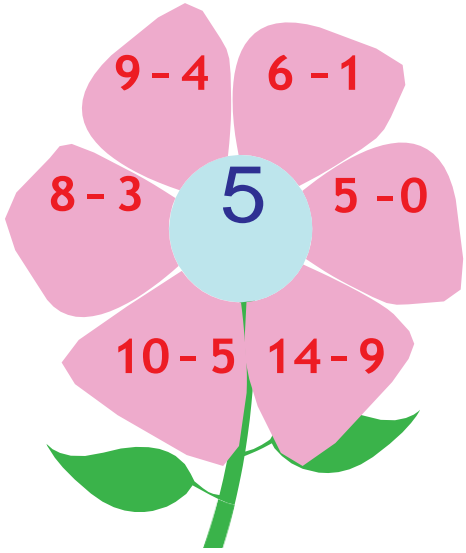