PUBLIC SCHOOL DARBHANGA

SESSION 2020 – 21
Class U.K.G. – Mathematics

Count and circle the correct Number:

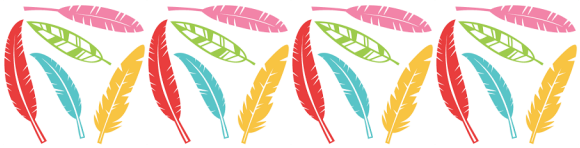

15	**20**	**12**

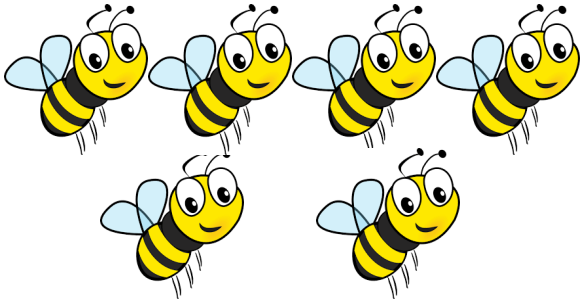

6	**16**	**4**

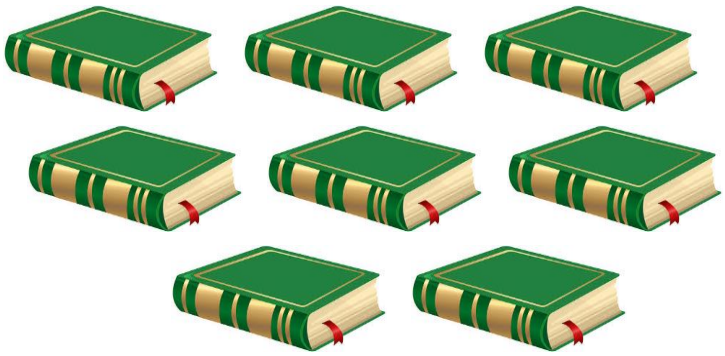

4	**3**	**8**

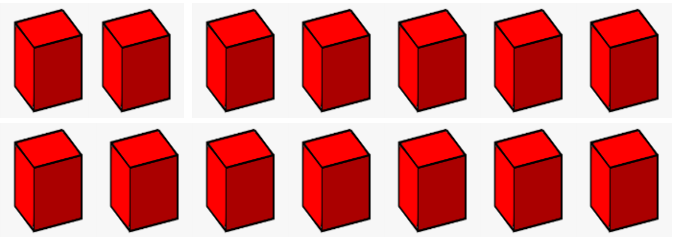

14	**9**	**1 8**

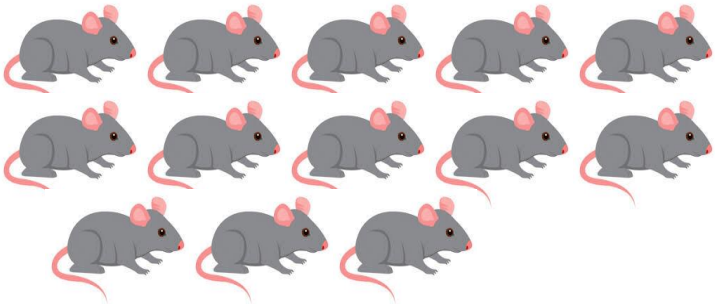

11	**13**	**10**

PUBLIC SCHOOL DARBHANGA

SESSION 2020 – 21
Class U.K.G. – Activity
Concept: Long and short

Colour/Circle the picture according to the question.

1 Encircle the shortest girl.

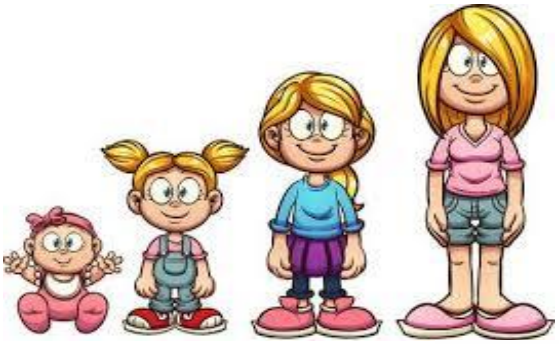

2 **Encircle the tree which is big**.

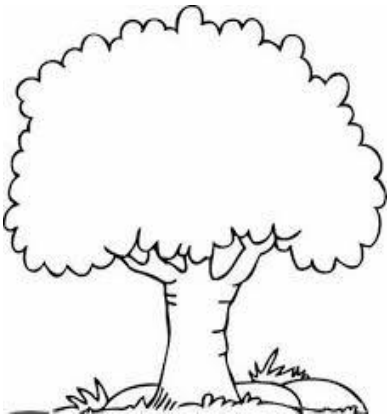

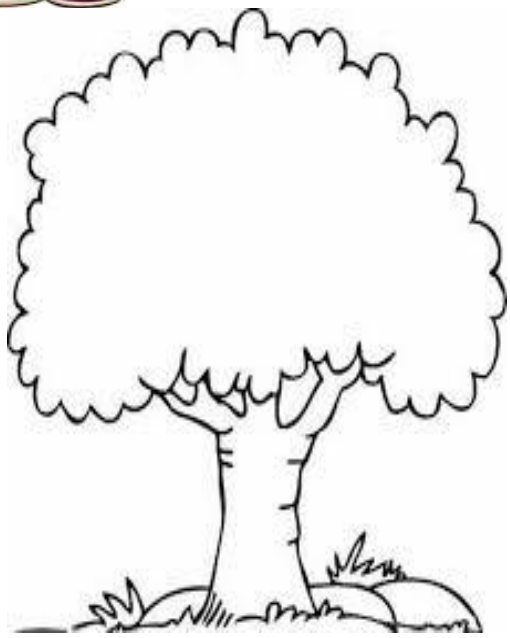

3 Colour the animal which has a long neck.

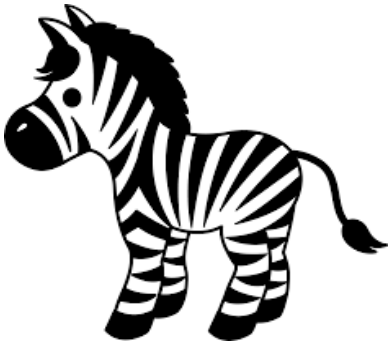

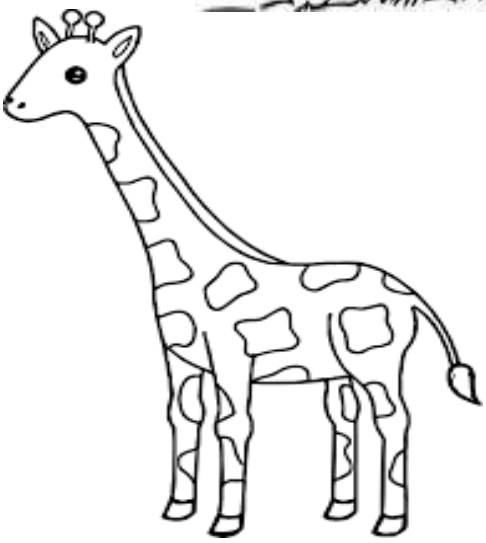