PUBLIC SCHOOL DARBHANGA

SESSION (2020-21)
SELF LEARNING WORKSHEET
SUBJECT-MATH
CLASS- 1

Topic- * Addition

Q1. Count and add.

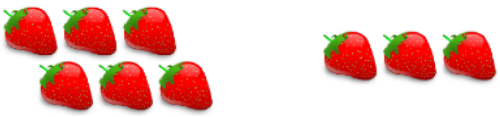

☐ + ☐ = ☐

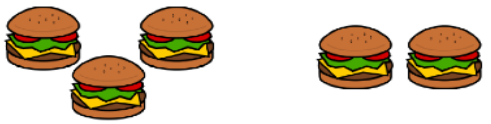

☐ + ☐ = ☐

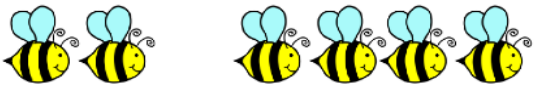

☐ + ☐ = ☐

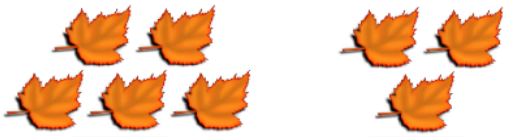

☐ + ☐ = ☐

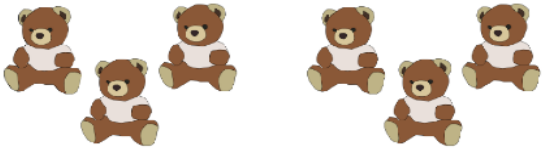

☐ + ☐ = ☐

Q2. Add on the number line

- **2 + 5 = _____**

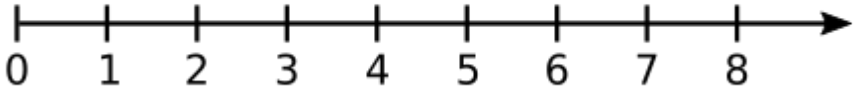

- **3 + 4 = _____**

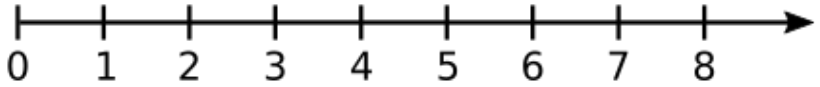

- **4 + 2 = _____**

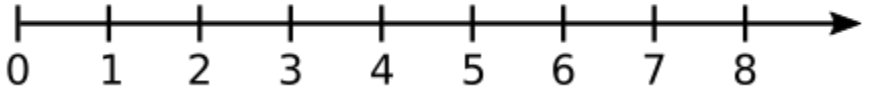

- **1 + 5 = _____**

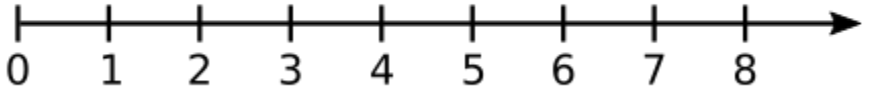